ADD MORE DONUTS

Help the baker understand how many donuts she needs for orders!
Add the donuts in each math problem and circle the correct total below.

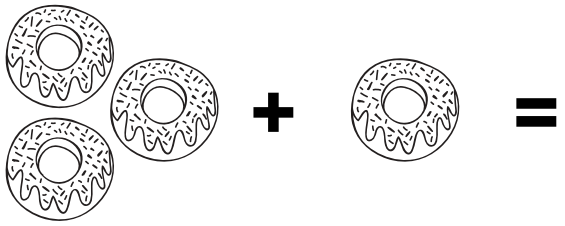

3 6 4

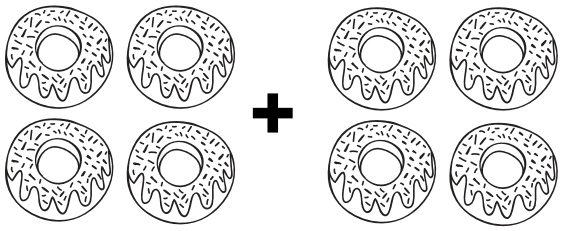

8 6 9

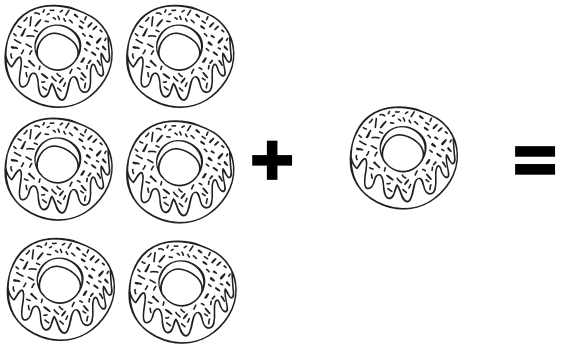

6 5 7

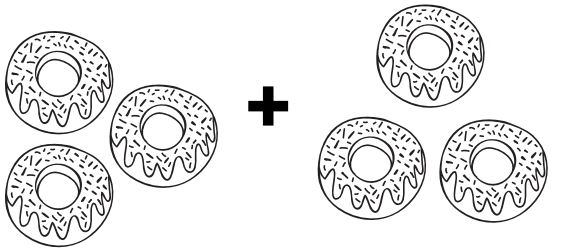

6 4 7

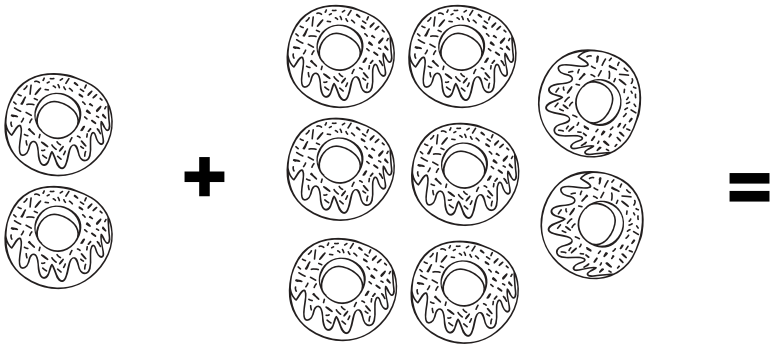

10 8 7

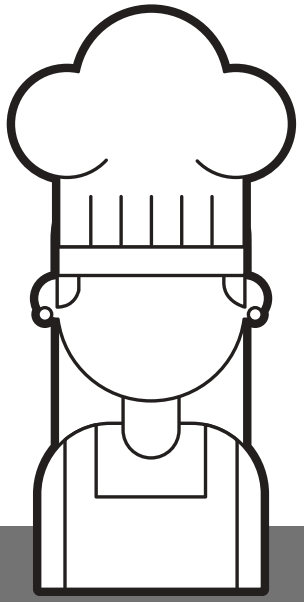